Ime in Priimek : _____

Datum : _____

**www.otroci.org**

**Otrokom in staršem prijazna stran na internetu**

**GEOMETRIJA**

1.

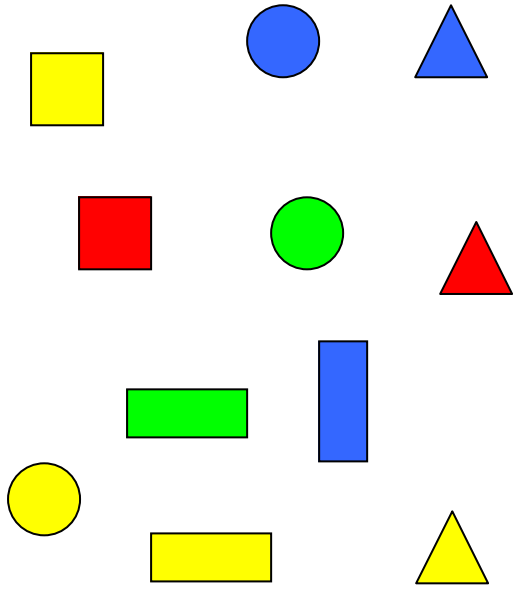

Razvrsti like po danih lastnostih v diagram.

| | | |
|---|---|---|
| | | |
| | | |
| | | |

2.

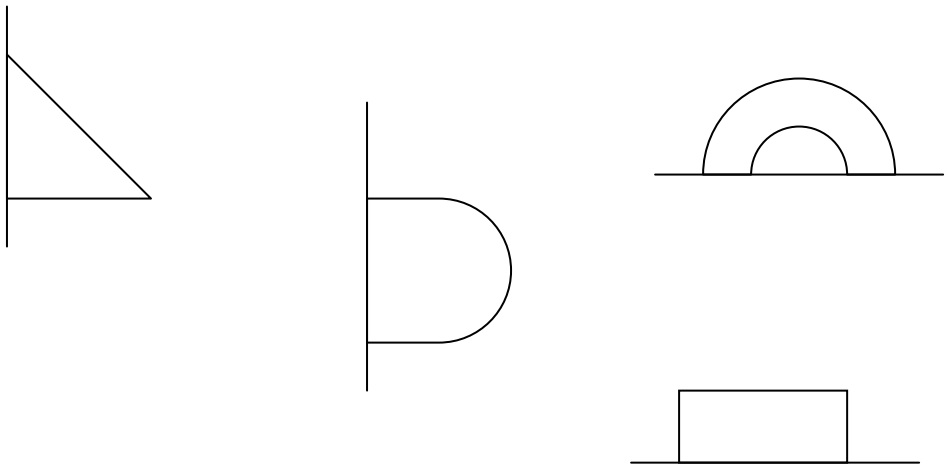

Nariši drugi del.

© Stran za Otroke http://www.otroci.org – Vse pravice pridržane. Izdelek je avtorsko delo in je zaščiten z zakonom o avtorskih pravicah. Nepooblaščeno kopiranje in uporaba v komercialne namene je PREPOVEDANA. Avtor NATAŠA ANDERLIČ.

**VSE TE UČNE LISTE (skupaj Z REŠITVAMI) in še ostale učne liste za MATEMATIKO (skupaj 200 učnih listov) dobite na CD-ju z učnimi listi. Za naročilo obiščite stran za otroke http://www.otroci.org**

**REŠITVE**

1.

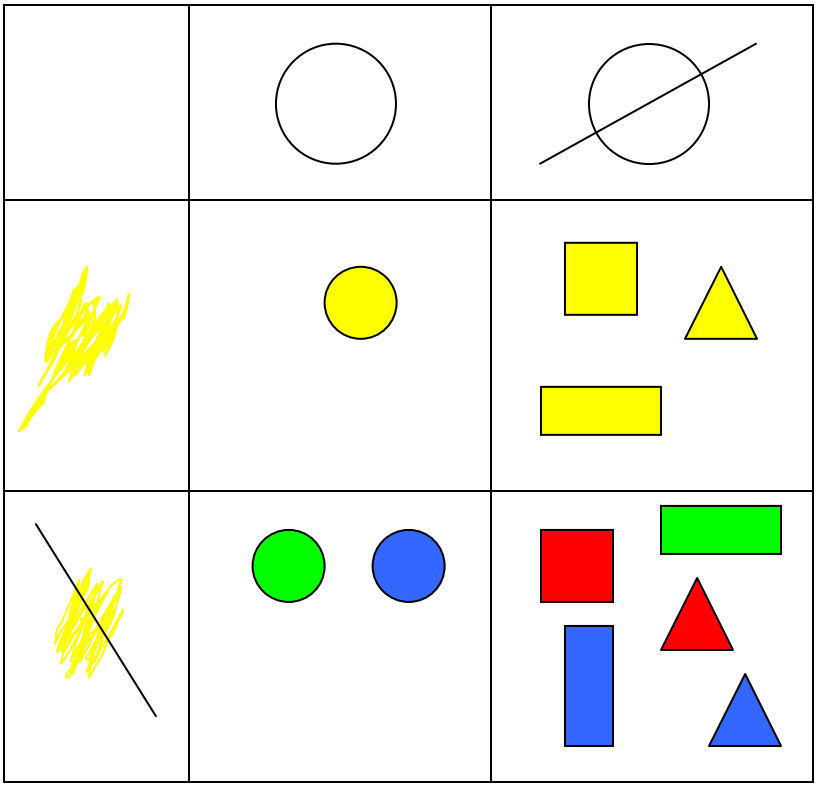

Razvrsti like po danih lastnostih v diagram.

2.

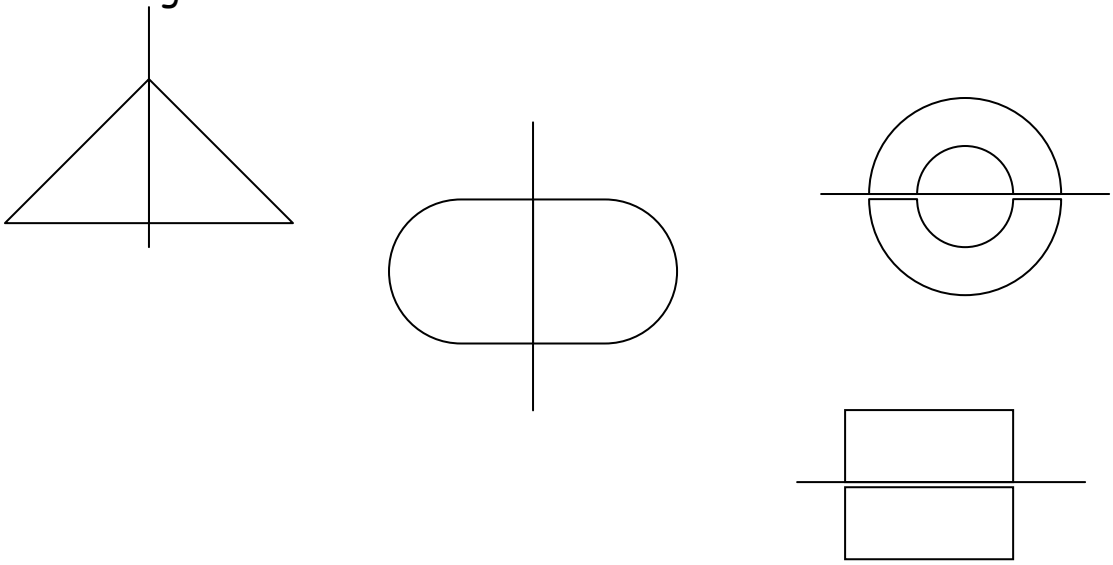

Nariši drugi del.

© Stran za Otroke http://www.otroci.org – Vse pravice pridržane. Izdelek je avtorsko delo in je zaščiten z zakonom o avtorskih pravicah. Nepooblaščeno kopiranje in uporaba v komercialne namene je PREPOVEDANA. Avtor NATAŠA ANDERLIČ.
**VSE TE UČNE LISTE (skupaj Z REŠITVAMI) in še ostale učne liste za MATEMATIKO (skupaj 200 učnih listov) dobite na CD-ju z učnimi listi. Za naročilo obiščite stran za otroke http://www.otroci.org**

© Stran za Otroke http://www.otroci.org – Vse pravice pridržane. Izdelek je avtorsko delo in je zaščiten z zakonom o avtorskih pravicah. Nepooblaščeno kopiranje in uporaba v komercialne namene je PREPOVEDANA. Avtor NATAŠA ANDERLIČ.
**VSE TE UČNE LISTE (skupaj Z REŠITVAMI) in še ostale učne liste za MATEMATIKO (skupaj 200 učnih listov) dobite na CD-ju z učnimi listi. Za naročilo obiščite stran za otroke http://www.otroci.org**